Lukumäärien 1–3 laskeminen

1.

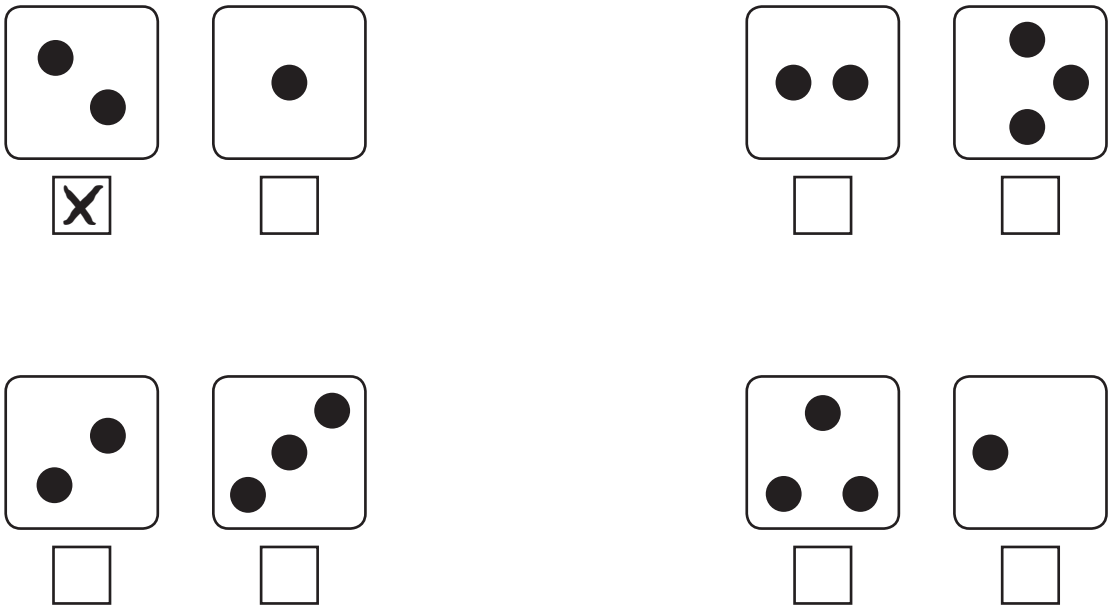

Rastita (X) kummassa laatikossa on **enemmän** palloja.

2.

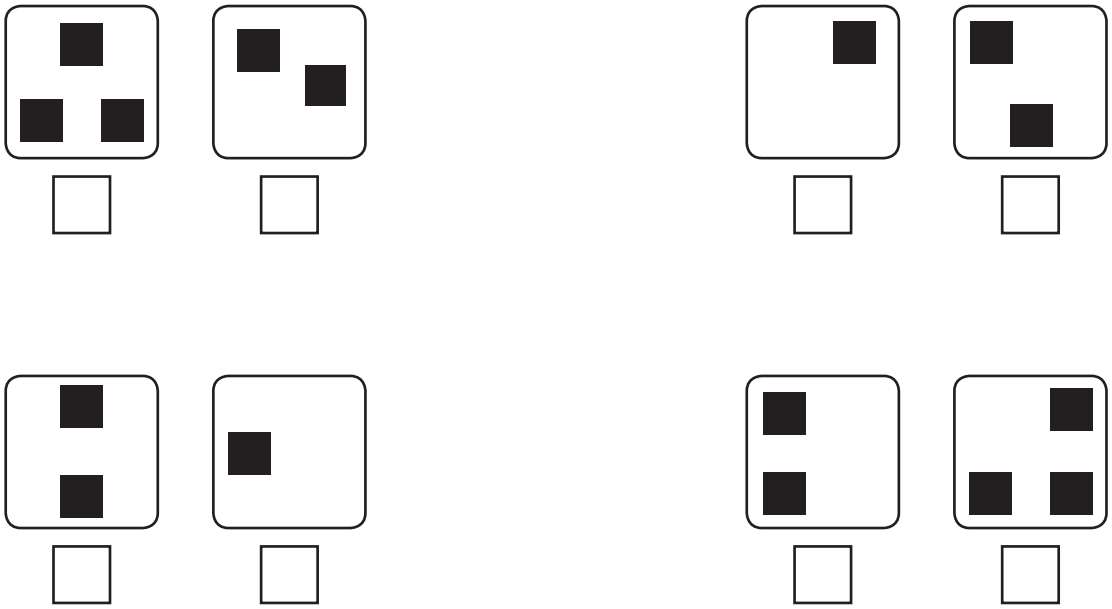

Rastita (X) kummassa laatikossa on **vähemmän** neliöitä.

© ThinkMath 2014

Lukumäärien 1–5 laskeminen

1.

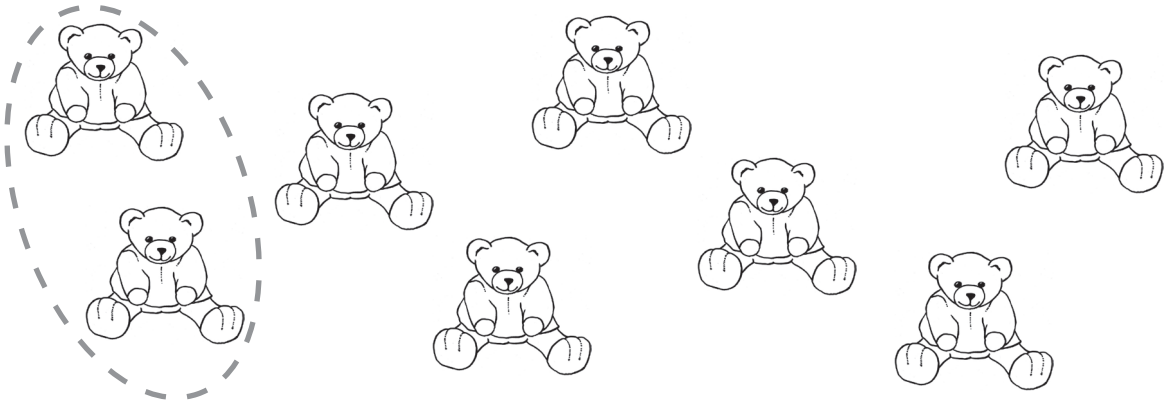

Ympyröi aina **kaksi** (2).

2.

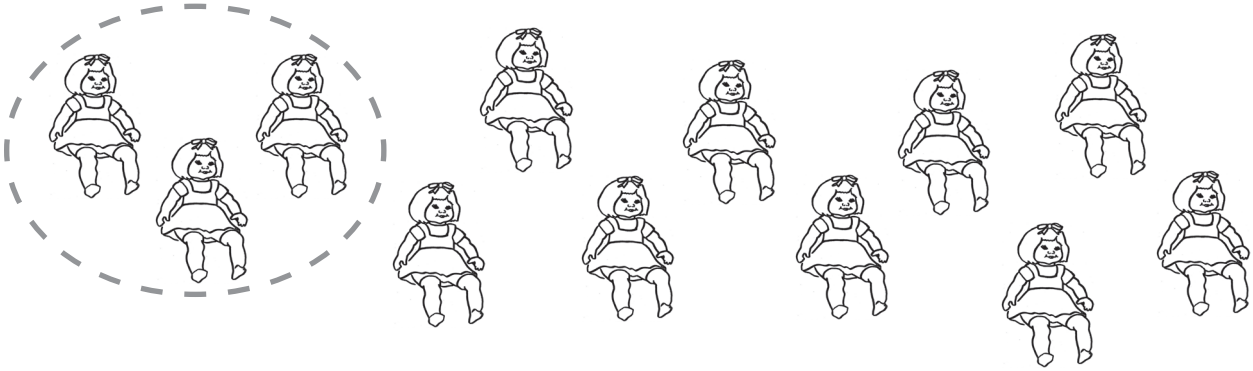

Ympyröi aina **kolme** (3).

3.

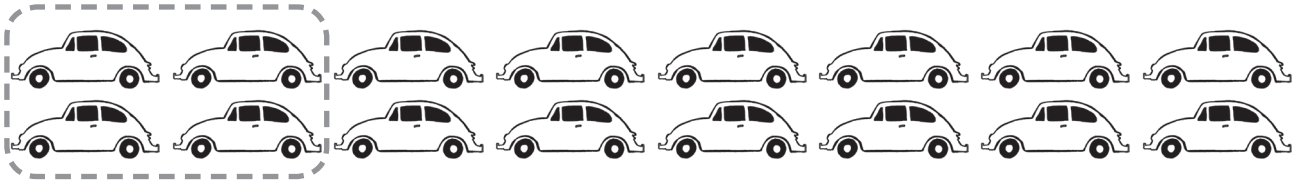

Ympyröi aina **neljä** (4).

4.

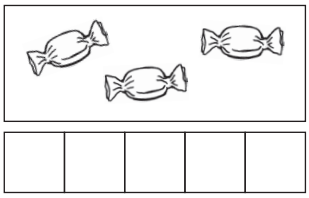

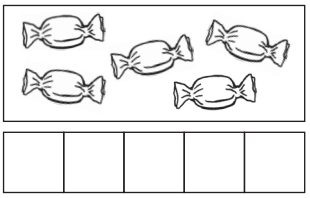

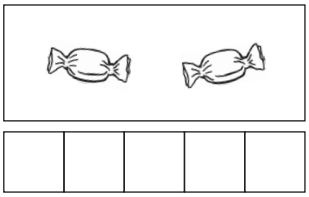

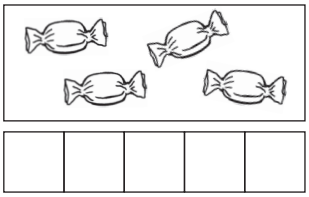

Rastita (X) **yhtä monta** ruutua, kuin laatikossa on karkkeja.

© ThinkMath 2014

Lukumäärät ja numeromerkit A

1. Kuinka monta eläintä? Ympyröi numero.

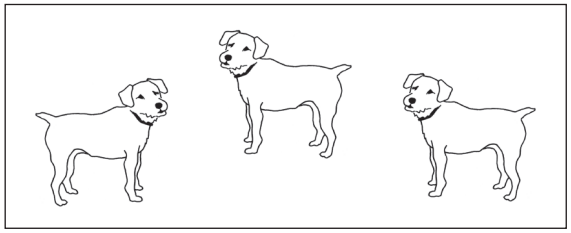

0 1 2 3 4 5

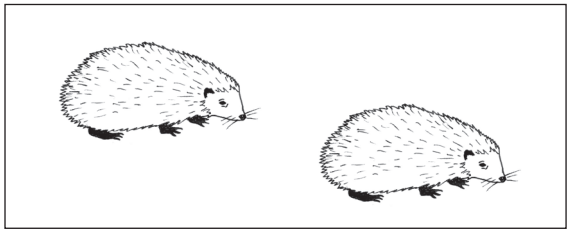

0 1 2 3 4 5

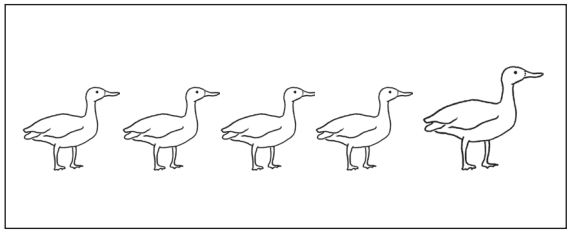

0 1 2 3 4 5

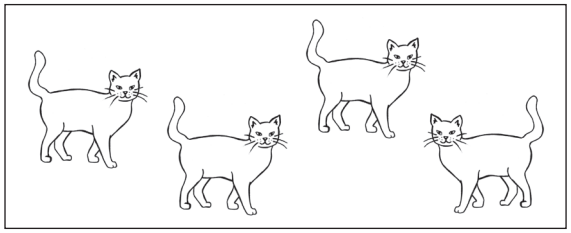

0 1 2 3 4 5

0 1 2 3 4 5

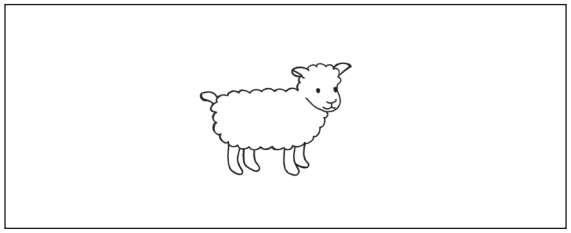

0 1 2 3 4 5

2. Piirrä koiralle numeron osoittama määrä luita.

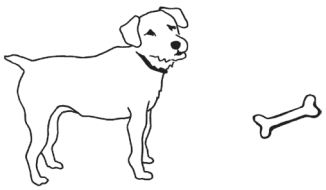

1

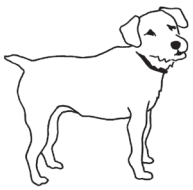

4

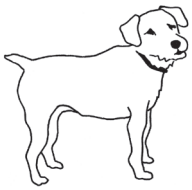

2

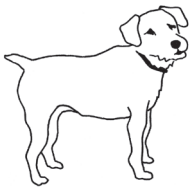

5

© ThinkMath 2014

Lukumäärät ja numeromerkit B

1. Kuinka monta esinettä on ruudukossa?

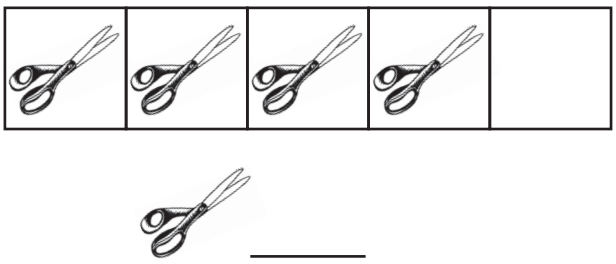

_____

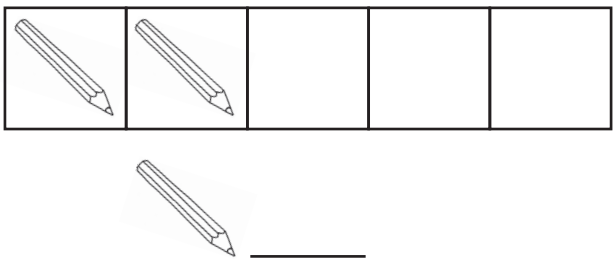

_____

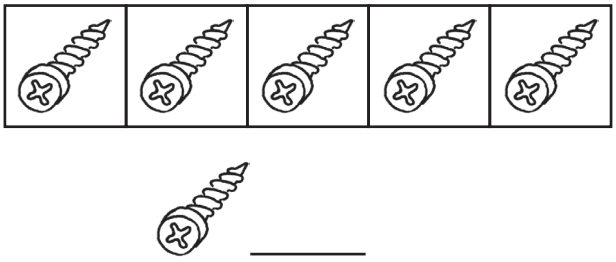

_____

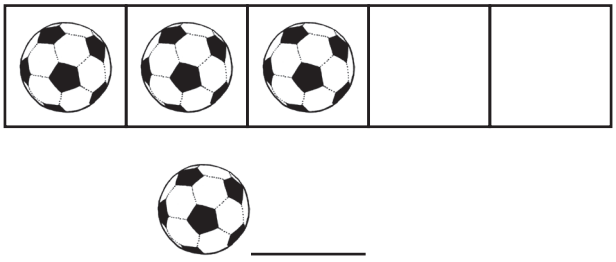

_____

2. Yhdistä viivalla samanlaiset kuviot numerojärjestyksessä. Väritä samanlaiset kuviot samalla värillä.

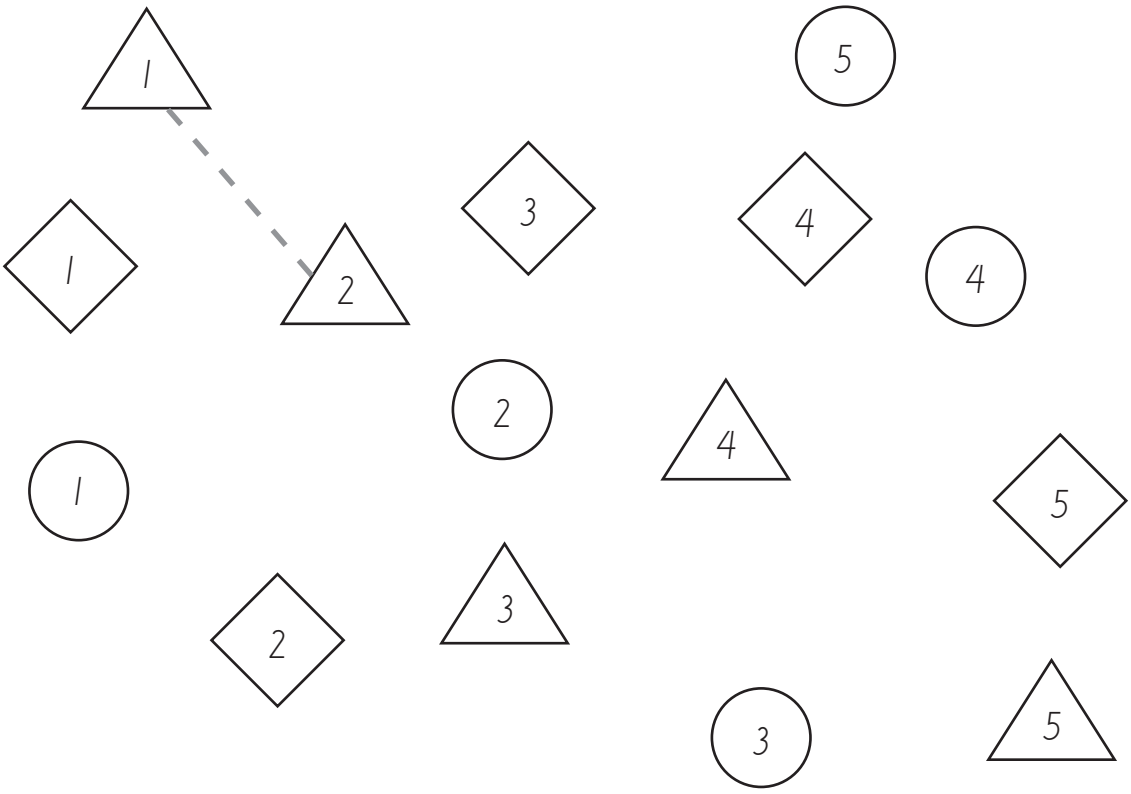

© ThinkMath 2014

Lukumäärät ja numeromerkit C

1. Kuinka monta palloa on ruudukossa?

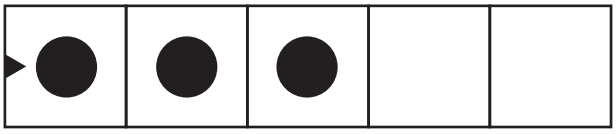

● _____

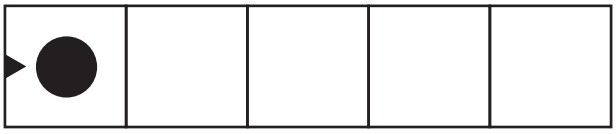

● _____

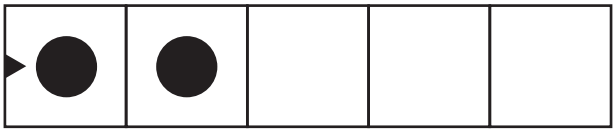

● _____

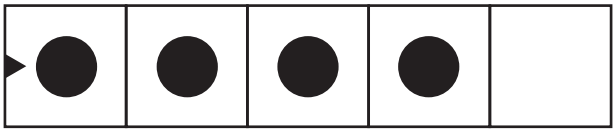

● _____

2. Piirrä ja väritä numeron osoittama määrä palloja.

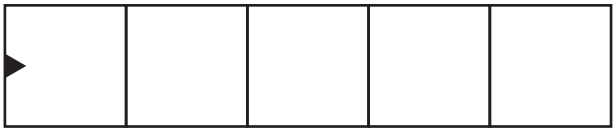

4

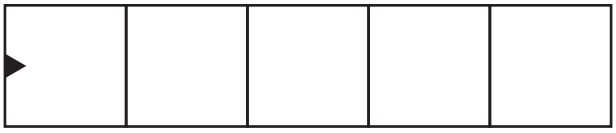

3

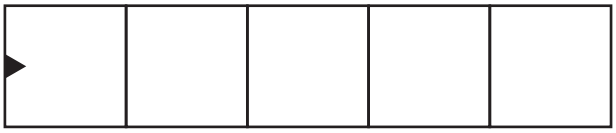

5

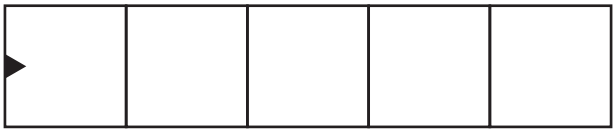

2

3.

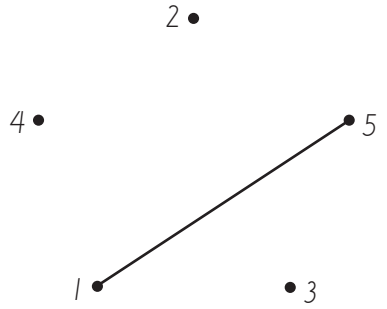

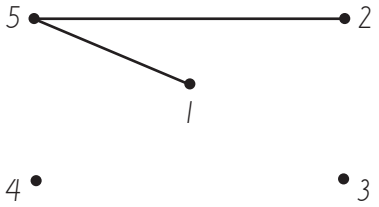

Yhdistä pisteet numerojärjestyksessä.

© ThinkMath 2014

Lukumäärien vertailua

1.

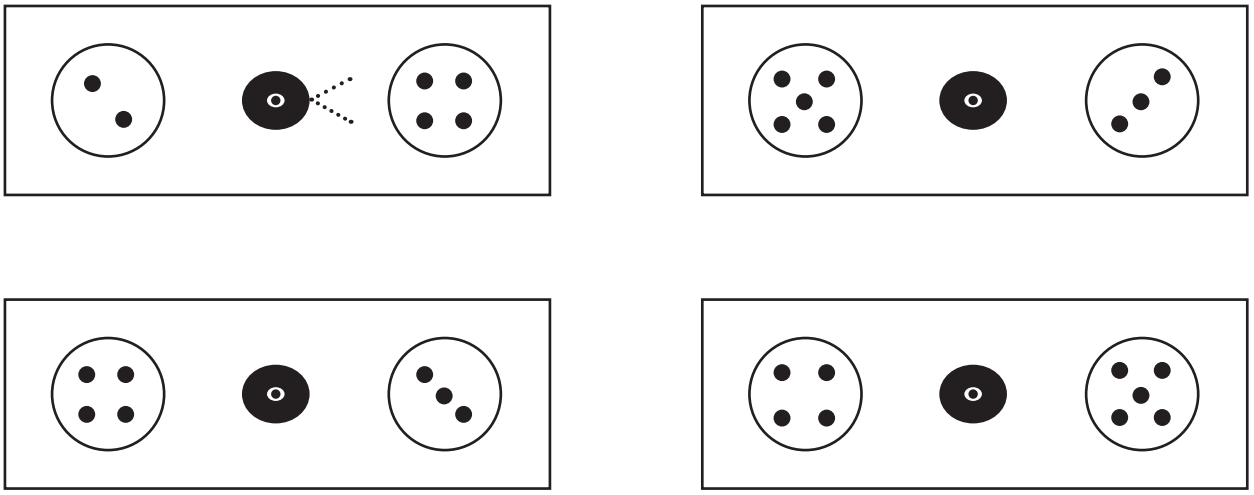

Kummalta puolelta lintu syö? Piirrä nokka aukeamaan siihen suuntaan, jossa on enemmän ruokaa.

2.

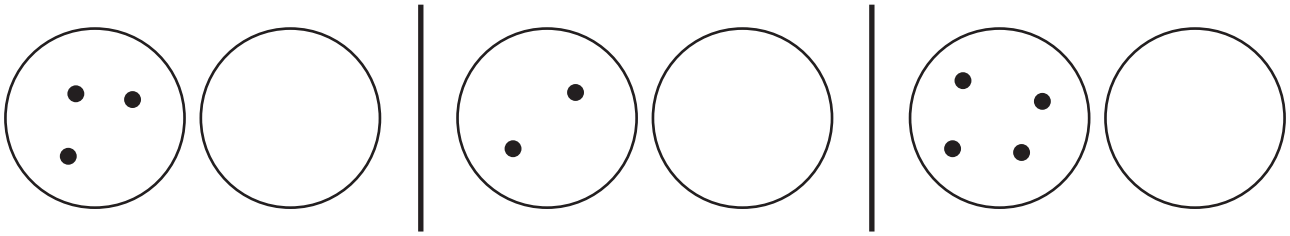

Piirrä tyhjälle lautaselle **yksi enemmän**.

3.

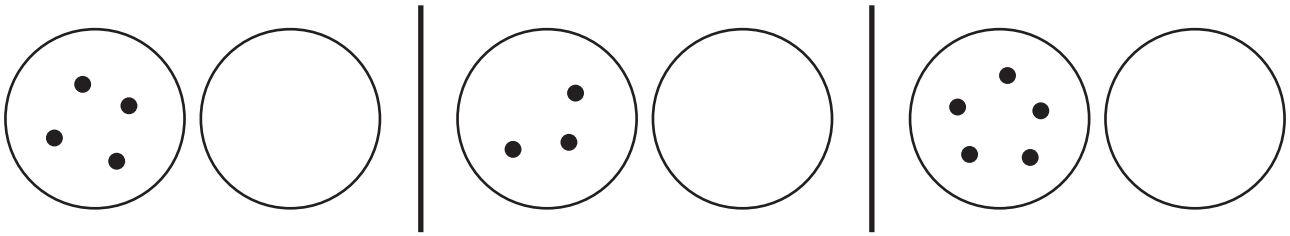

Piirrä tyhjälle lautaselle **yksi vähemmän**.

© ThinkMath 2014

Lukujen vertailua

1.

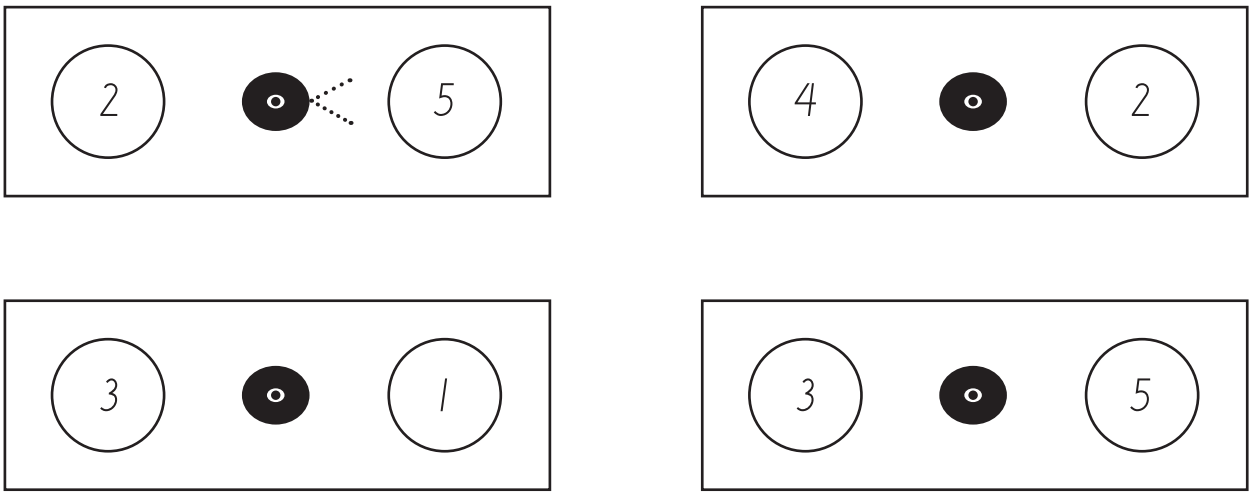

Kummalla puolella on **suurempi** luku? Piirrä nokka aukeamaan siihen suuntaan.

2.

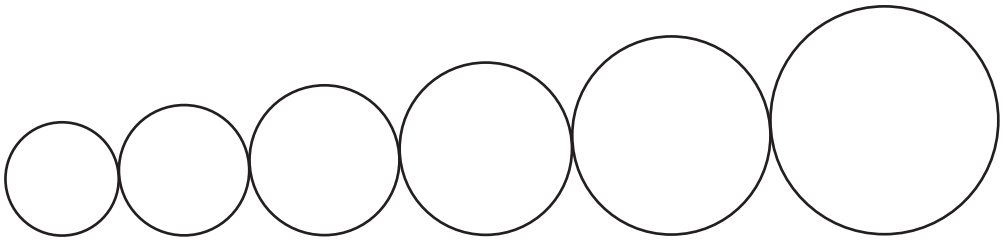

Järjestä luvut **pienimmästä suurimpaan**. Merkkaa numerot ympyröihin.

3 1 5 2 4 0

3.

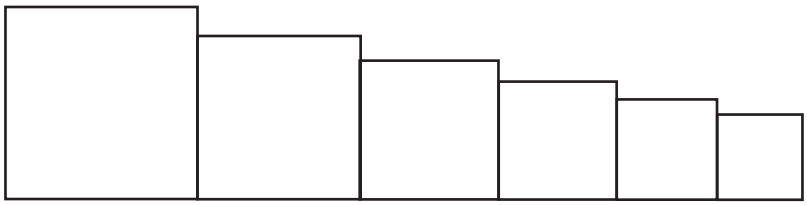

Järjestä luvut **suurimmasta pienimpään**. Merkkaa numerot laatikoihin.

0 5 1 4 2 3

© ThinkMath 2014

Järjestysluvut 1.–5., joka 2. ja 3.

1. Katso ja sano kuinka mones esine pitää värittää ja väritä se.

3.

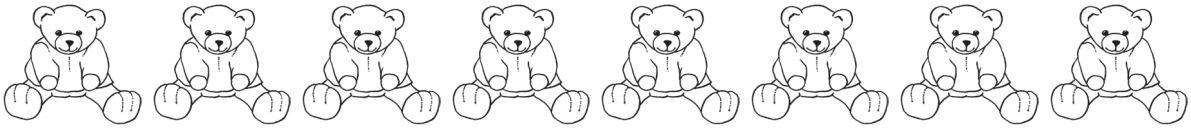

2.

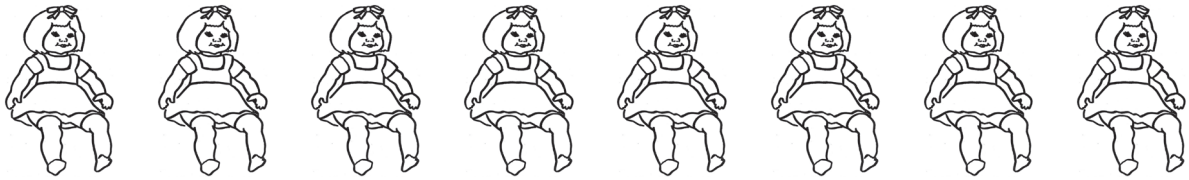

5.

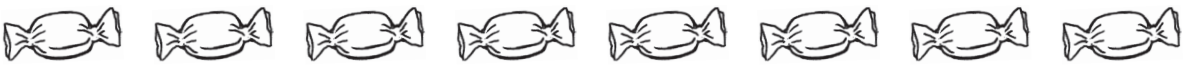

2.

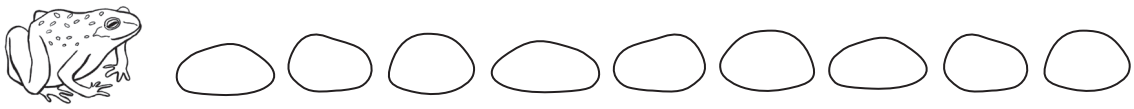

Sammakko hyppää **joka toiselle** kivelle. Väritä ne kivet, joille sammakko hyppää.

3.

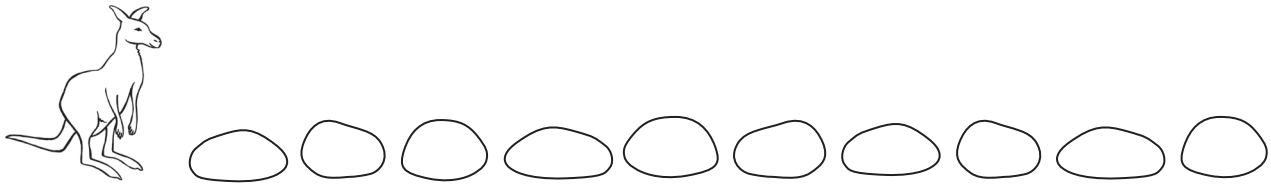

Kenguru loikkaa **joka kolmannelle** kivelle. Väritä ne kivet, joille kenguru loikkaa.

© ThinkMath 2014

Lukumäärät viiden kautta

1.

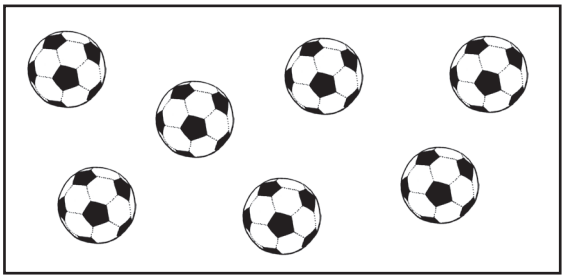

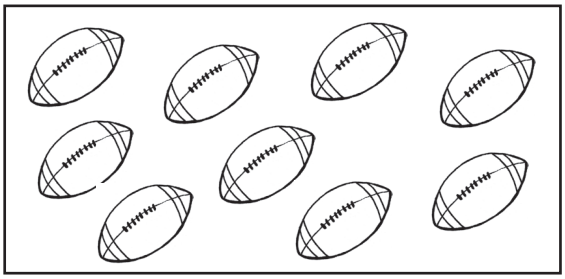

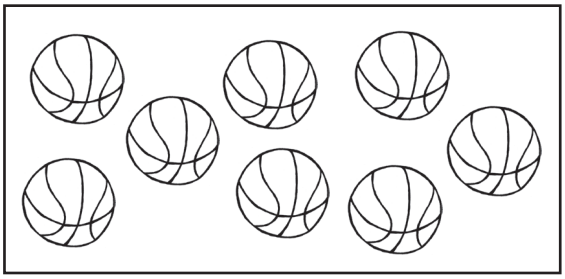

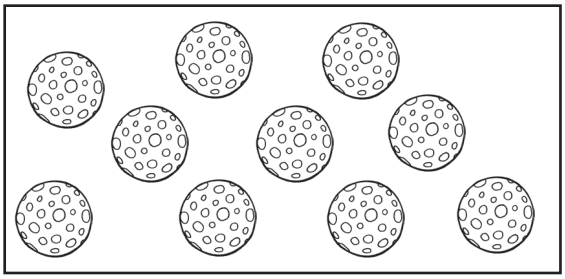

Rastita (X) **yhtä monta** ruutua, kuin laatikossa on palloja.

2. Väritä lukumäärä kahdella värillä. Toinen osa on aina viisi.

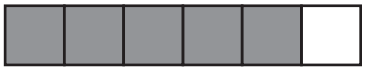

6 on 5 ja 1

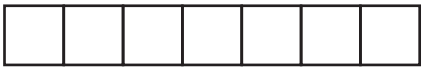

7 on 5 ja ____

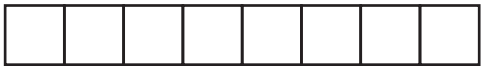

8 on 5 ja ____

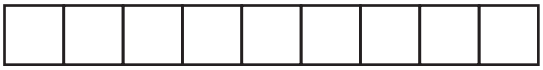

9 on 5 ja ____

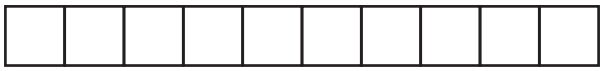

10 on 5 ja ____

© ThinkMath 2014

Lukumäärä-numeromerkki 6–10 A

1. Kuinka monta eläintä? Ympyröi numero.

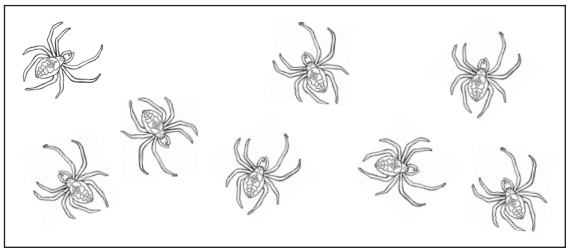

5 6 7 8 9 10

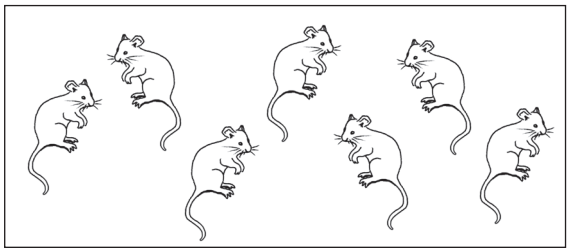

5 6 7 8 9 10

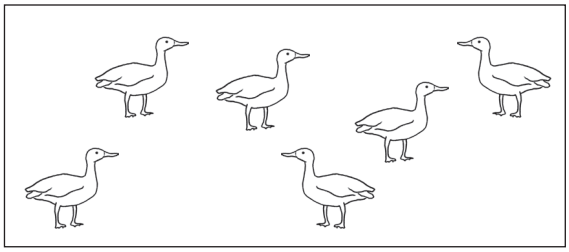

5 6 7 8 9 10

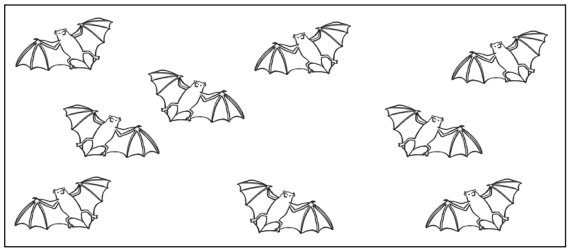

5 6 7 8 9 10

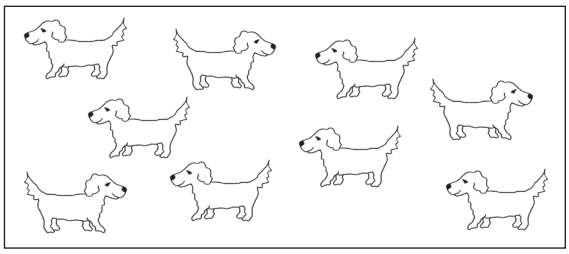

5 6 7 8 9 10

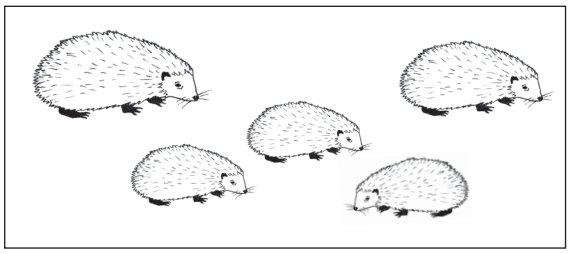

5 6 7 8 9 10

2. Kumpia eläimiä on enemmän? Rastita (X)

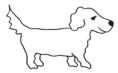 6	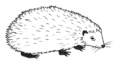 8	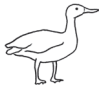 9	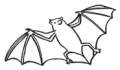 5	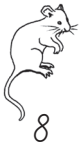 8	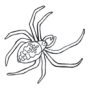 7
	X				
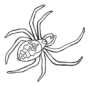 4	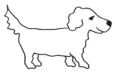 7	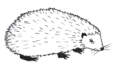 7	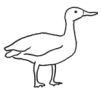 6	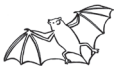 9	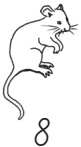 8

© ThinkMath 2014

Pisteestä pisteeseen

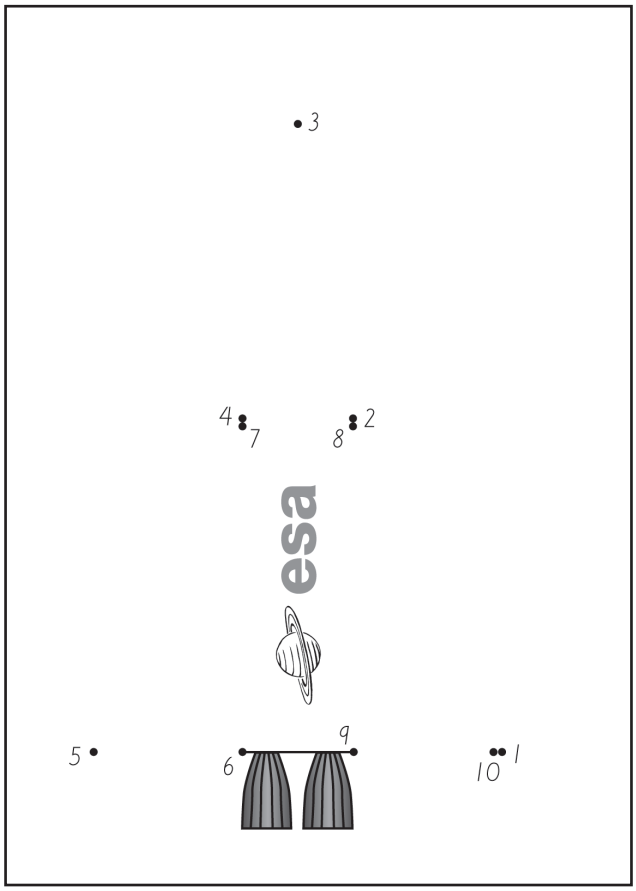

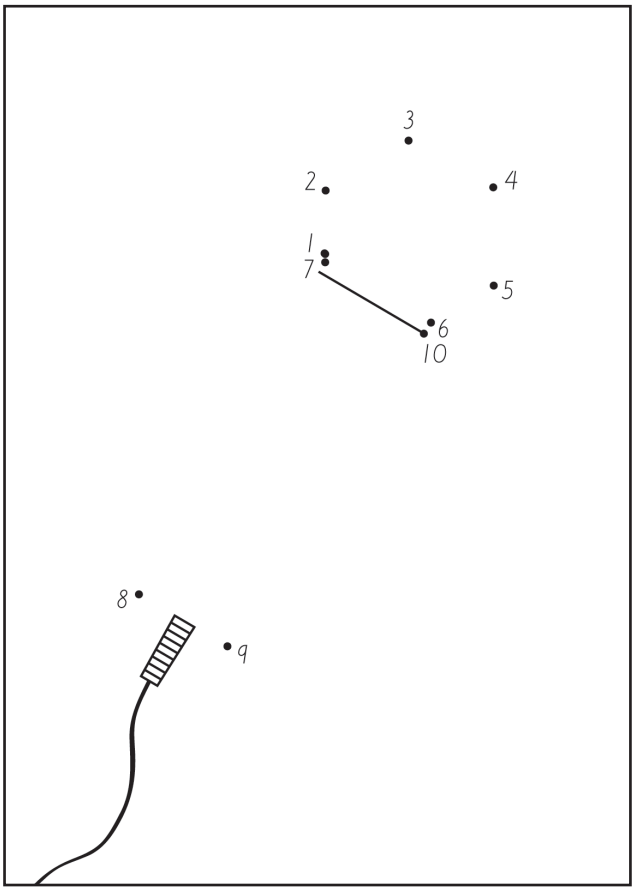

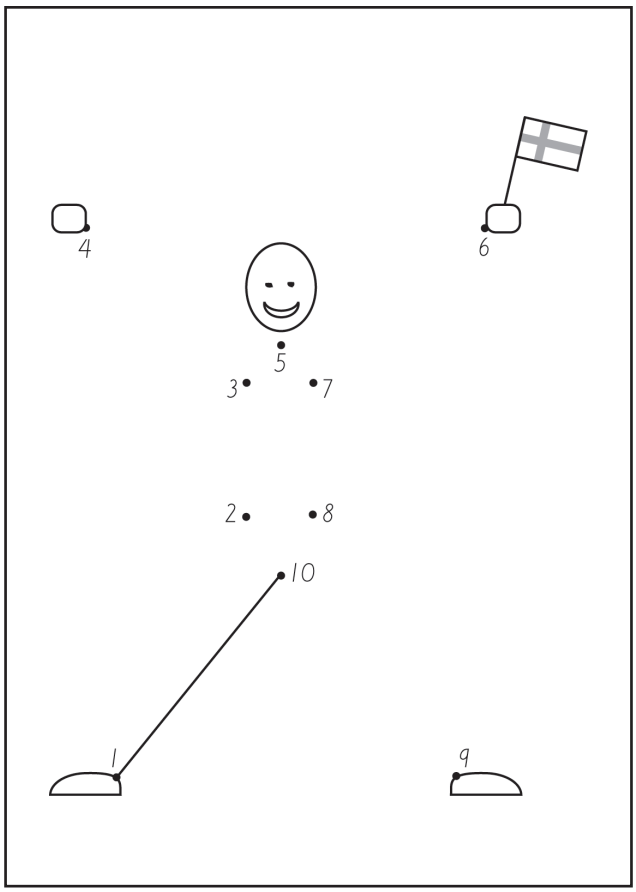

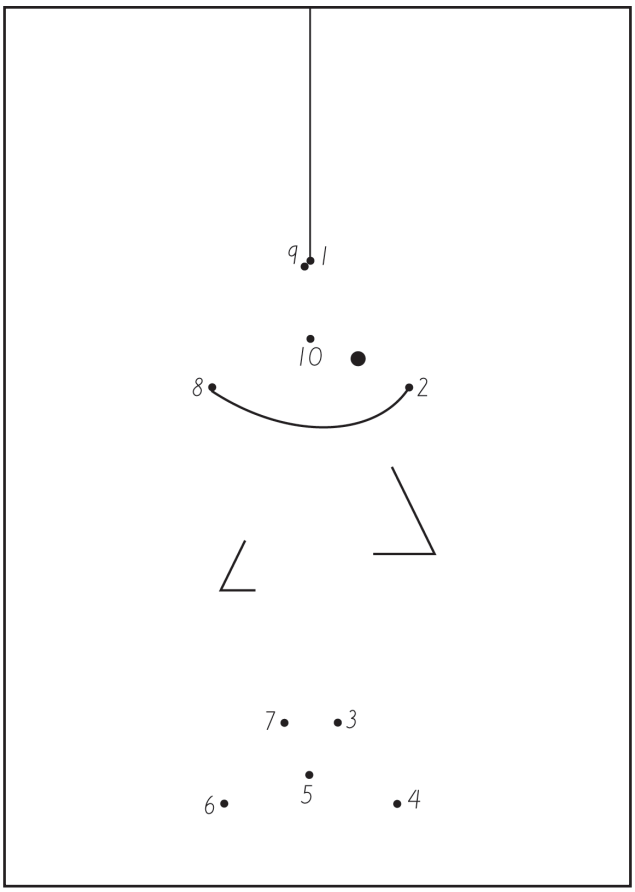

© ThinkMath 2014

Lukumäärät 6–10

1. Kuinka monta esinettä ruudukossa on?

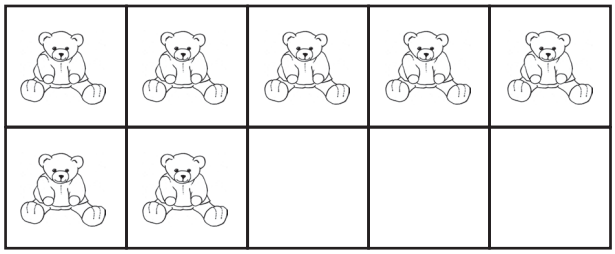

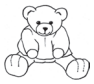

_____

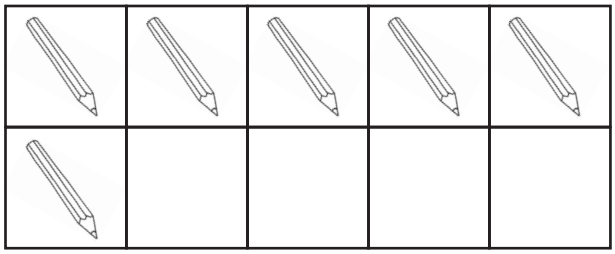

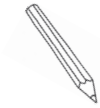

_____

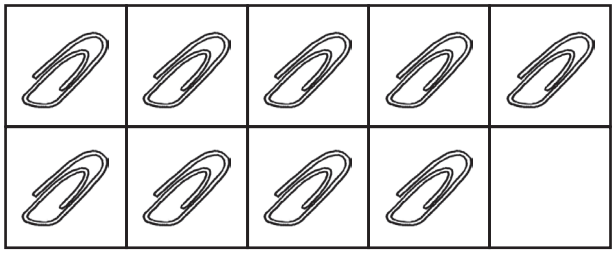

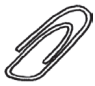

_____

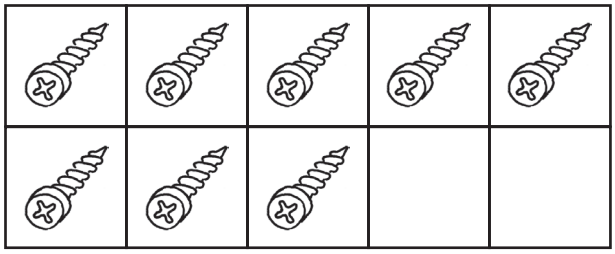

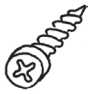

_____

2. Rahapussissa on viisi euron kolikkoa. Piirrä puuttuvat euron kolikot.

8 e

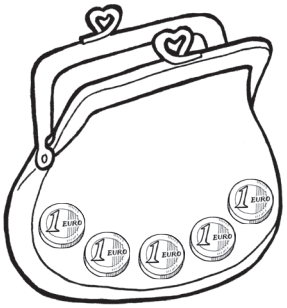

10 e

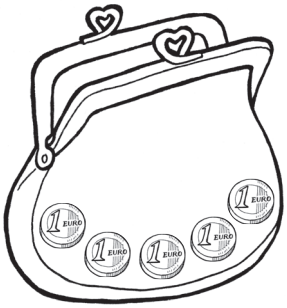

7 e

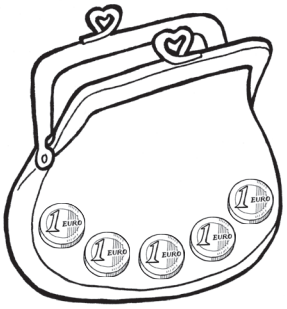

9 e

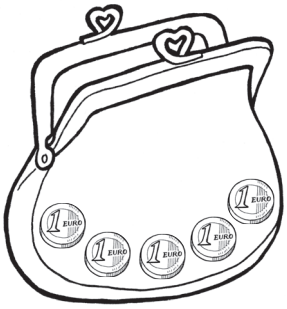

© ThinkMath 2014

Lukumäärä-numeromerkki 6–10 B

1. Kuinka monta palloa on ruudukossa?

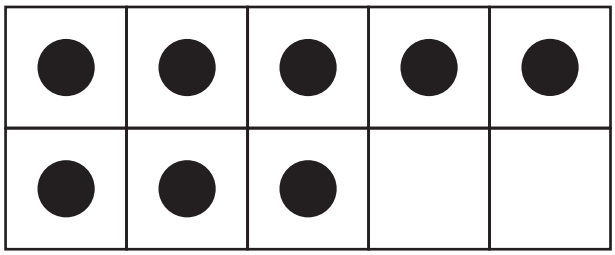

● _____

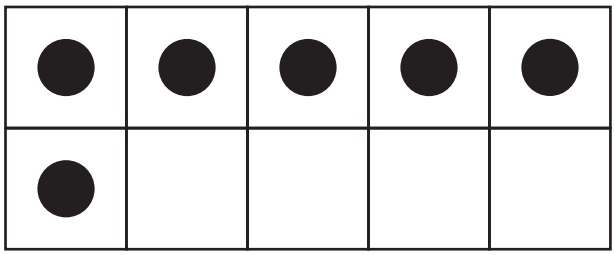

● _____

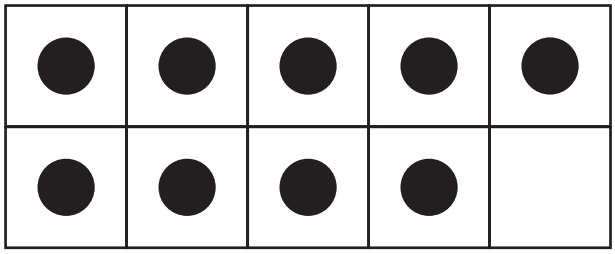

● _____

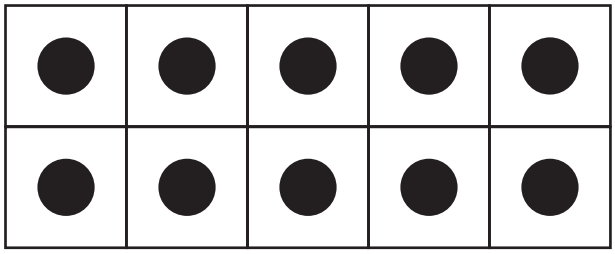

● _____

2.

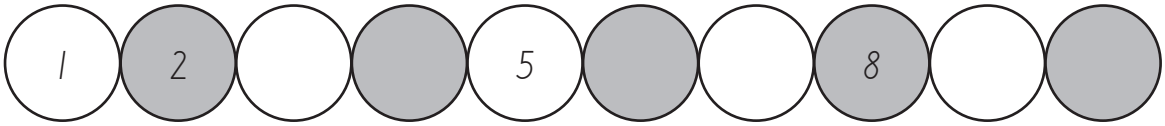

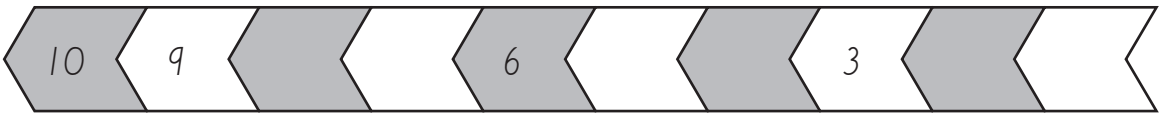

Merkitse puuttuvat numerot lukujonoon.

© ThinkMath 2014

Lukumäärä-numeromerkki 1–10

1.

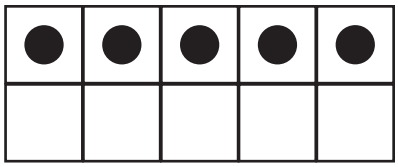

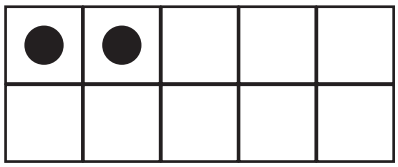

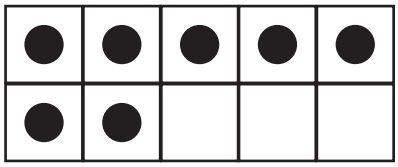

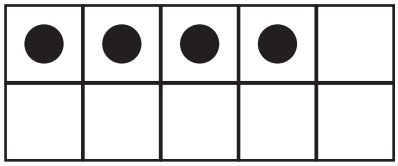

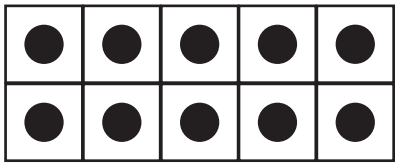

Yhdistä viivalla lukumäärä ja numero.

1

2

3

4

5

6

7

8

9

10

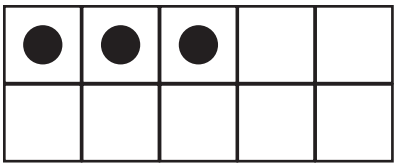

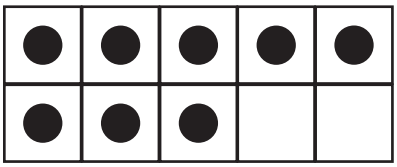

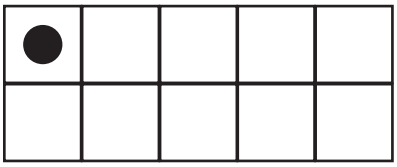

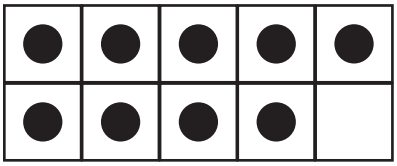

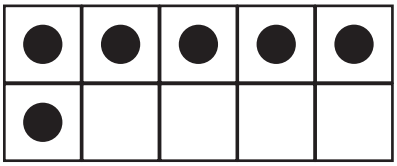

2. Piirrä ja väritä numeron osoittama määrä palloja.

9

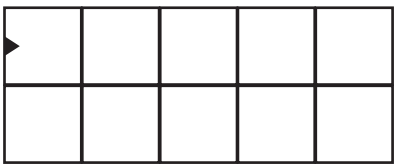

6

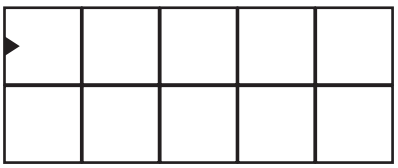

7

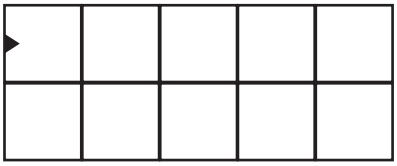

8

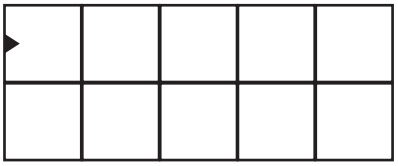

© ThinkMath 2014